Holy Spirit School
Level 4
(For those who have just completed Grade 4)
Summer Math and Language Arts Workbook

Name

_____

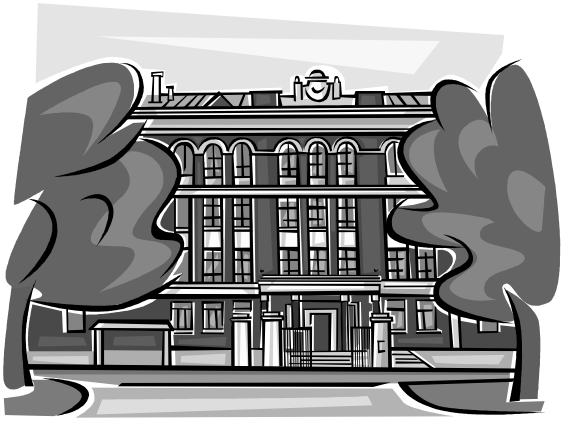

Holy Spirit School
Level 4
Math and Language Arts Workbook

Parents,

Often times we find that students do not retain the skills they learned during the school year throughout the summer. This workbook is designed for students to complete over the summer. It is meant to review and reinforce the skills learned in the grade level just completed. The pages should take only a few minutes each. This will help to ensure retention of skills learned making the beginning of the next school year much easier for the students. Please note that completing the book all at one time defeats the purpose of the sustained practice over the summer.

You may find that your child will need you to read the directions but let your child record the answers. You may also find that a little extra review or instruction is needed.

Please have your child bring the completed workbook to school on the first day and give it to his/her homeroom teacher.

Thank you,
Holy Spirit School Faculty

Lesson #1

Show your work.

3,007 – 1,432 2,643 + 726 7,996 – 2,358

$\frac{11}{15} - \frac{6}{15} =$ $\frac{9}{12} + \frac{4}{12} =$ Put your answers in simplest form.

Show your work.

15 x 10 55 x 70 92 x 90 40 x 77

The answer to a division problem is called _____.

Use words to write *67,392*

Circle the number in the hundredths place. Underline the number in the thousandths place.

34.196

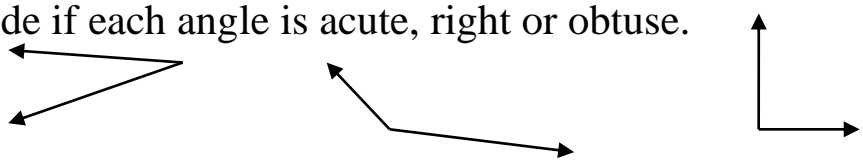

Decide if each angle is acute, right or obtuse.

Lesson #2

Nouns can be singular (one) or plural (more than one). Decide if the underlined noun is singular or plural. Write *S* for singular, *P* for plural.

1. Their train sped past many <u>sheep</u> grazing in the field. _____
2. A <u>man</u> was working in the field with his son. _____
3. My sister grows <u>bushels</u> of radishes. _____

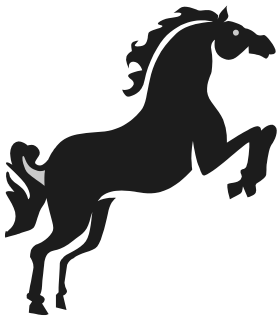

Object pronouns include *me, you, him, her, it, us, you* and *them*. Write an object pronoun to replace the underlined noun(s).

1. The horses carried <u>Tate and John</u> to the stable.
   _____
2. We couldn't see <u>Erin</u> because the fog was thick.
   _____
3. Mom gave <u>Mark and me</u> a ride to practice.
   _____

Change each singular noun to a plural. Check for correct spelling!

Library _____ store _____ church _____

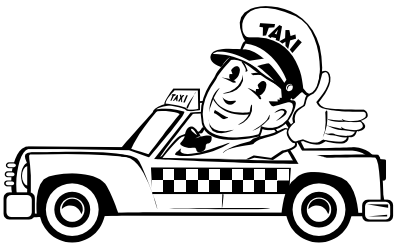

Underline each noun in the sentences.

1. A taxi took the family to an inn.
2. A long crack appeared in the sidewalk.
3. Our team bought new uniforms for the tournament.

Lesson #3

Find the missing factors.

3 x ____ = 27 5 x ____ = 20 8 x ____ = 48 ____ x 7 = 42

List the first 5 multiples of each number.

6:
10:
12:

Show your work.

168 ÷ 8 329 ÷ 5 926 ÷ 4

43	21	35
x 57	x 71	x 15

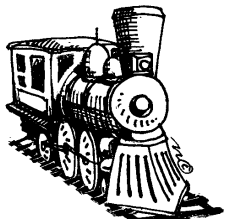

Grace arrived at the museum at 9:15 A.M. It took 15 minutes to walk from her house to the train. She waited 10 minutes for the train. The train ride was 20 minutes. Then she walked 10 minutes from the train station to the museum. At what time did Grace leave her house to go to the museum?

Lesson #4

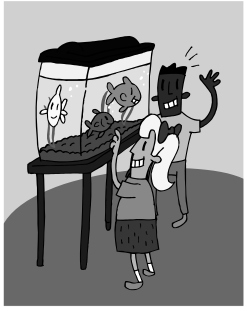

An action verb tells what people or things do. Underline the action verb in each sentence.

1. Rita cleaned the class aquarium.
2. The scientists dug for dinosaur bones.
3. Deserts cover a large part of the American Southwest.

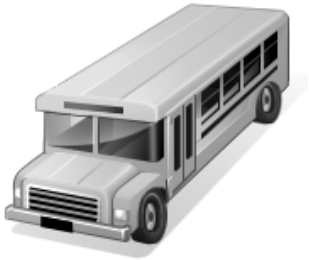

A verb may be more than one word. The main verb is the most important verb and the helping verb comes before it. Example: Albert <u>is training</u> for a marathon. Circle the helping verb and underline the main verb in each sentence.

1. Samantha was cleaning her bedroom.
2. Jacob has waited for the bus for thirty minutes.
3. Mom will cook dinner when she gets home.

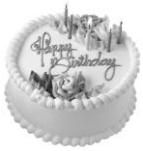

The tense of a verb lets you know if something happened in the past, in the present, or in the future. Many past tense verbs end in *–ed*. Future tense verbs use the helping verb *will.* Tell whether the verb in each sentence is past, present or future.

1. Michelle likes to bake birthday cakes. _____
2. I finished reading a book yesterday. _____
3. The librarian will help me find a new book tomorrow. _____

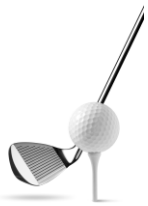

Underline the verb(s) in each sentence.

1. Someday I will write a book about dolphins.
2. Computers help people in many ways.
3. My grandfather plays golf every Tuesday.

Lesson #5

Complete the function table.

Input	X	8	10	12	16
Output	Y	4	6	8	_____

42 ÷ 6 = _____ 81 ÷9 = ____ 63 ÷7 = _____ 78 ÷5 = _____

Find the ending time.

Start time: 4:15 pm

Elapsed time: 35 min.

Ending time:

Find the mean.

3, 3, 13, 8, 8

How many seconds are in 5 minutes?

802	915	6,119
x 6	x 4	x 7

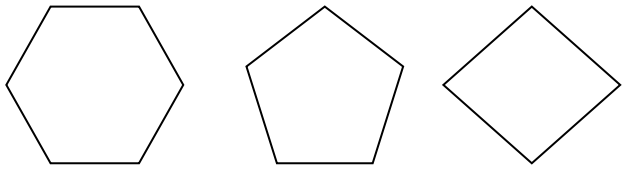

Circle the hexagon.

How many dimes are in $4.00?

Lesson #6

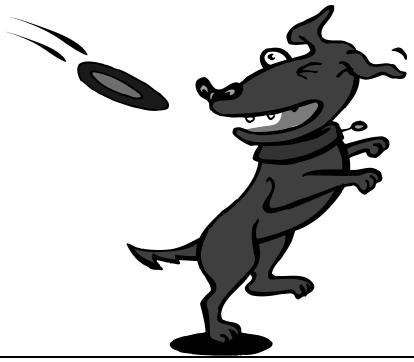

An adjective gives information about a noun – how many or what kind. Underline the adjective in each sentence.

1. It took four months to train our dog to do tricks.
2. Now she can fetch small sticks.
3. Trooper is a wonderful pet!

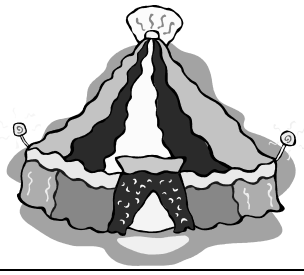

Put an adjective in the blank to complete each sentence.

1. My _____ brother lost his new shoes.
2. Dad bought a _____ tent so we could camp.
3. The circus had _____ clowns.

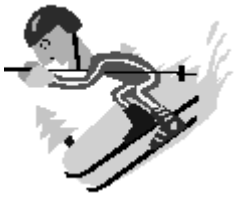

A, an, and *the* are special adjectives called articles. Use one of the words to complete each sentence.

1. _____ students went on a skiing trip.
2. They had _____ contest to see who was the fastest.
3. _____ award was given to the winner.

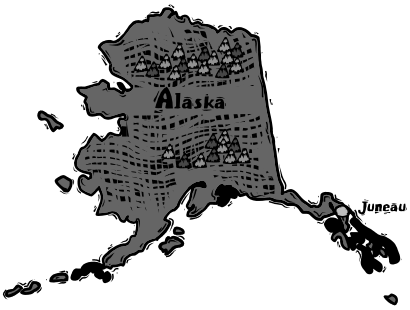

You can compare nouns using adjectives with *–er* and *–est*. Use the word in parenthesis and add the correct ending.

1. Alaska is not the _____ state. (new)
2. Every state except Hawaii is _____ than Alaska. (old)
3. Alaska is the _____ of all states. (big)

Lesson #7

Use >, <, or =.

$\frac{2}{3}$ ◯ $\frac{5}{6}$ $\frac{4}{10}$ ◯ $\frac{6}{8}$ $\frac{3}{8}$ ◯ $\frac{2}{4}$

Write the value of the underlined digit.

2,<u>3</u>90,174 6,<u>3</u>19

Circle the quotient. Underline the divisor.

$42 \div 6 = 7$

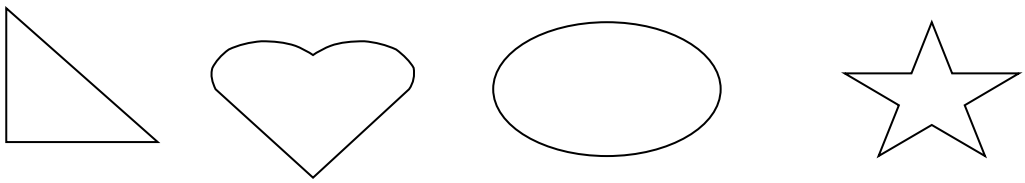

Draw a line of symmetry for each figure.

Tom has a fish tank that is 3 feet long. How many inches long is the tank?

1 centimeter = _____ millimeters
1 kilometer = _____ meters

The two numbers being multiplied in a multiplication problem are called _____.

Write *56,123* in expanded form.

Lesson #8

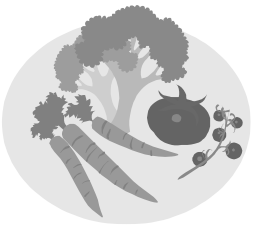

The complete subject tells who or what is doing something in a sentence. The complete predicate tells the action that the subject is doing. Draw a line between the complete subject and the complete predicate.

1. Mr. Green has a large vegetable garden.
2. The fencing around it protects against rabbits and squirrels.
3. Mr. Green's family will eat the vegetables this summer.

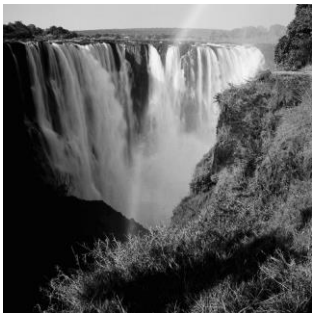

Proper nouns name a specific person, place or thing. They always begin with a capital letter. Circle each noun in the sentences. Use editing marks to show any proper noun that needs to be capitalized.

1. On friday uncle leo brought a newspaper to our house.

2. A big parade will march down main street.

3. Tom and sally visited niagara falls on vacation.

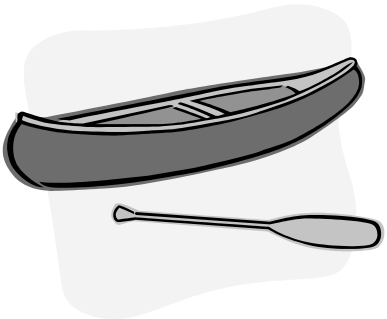

A possessive noun shows ownership. When it is one, add *'s*. When it is plural, add *s'*. Use a red pen, marker or crayon to place the *'* (apostrophe) where it belongs.

1. The womens canoe tipped over.
2. The teachers rule was to stay in our seats.
3. The familys tent was big enough for five people.

Lesson #9

Round to the nearest hundredth.

12.065 4.971 7.989

Mark is 64 markers to share with 8 friends. How many markers will each friend receive?

7,192	54,000	160
- 6,928	- 3,652	- 59

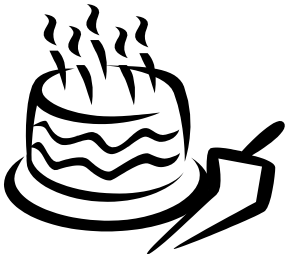

Kim is buying candles to put on a cake. The candles come in boxes of 6. How many boxes does she need to buy in order to have 10 candles on the cake?

The answer to an addition problem is called the _____.

Use >, <, or =.

$\frac{2}{3} + \frac{2}{3}$ ◯ 1 $\frac{1}{2}$ ◯ $\frac{7}{8} - \frac{3}{8}$

The answer to a division problem is called the _____.

Lesson #10

Write these sentences correctly. Add capital letters and end marks. Write each run on sentence as two sentences.

1. the newspaper reporter wrote an article about flying it was fascinating

2. i think it would be fun to be an astronaut like neil Armstrong

3. would you consider space flight

When you write the title of a book, a magazine or a newspaper, capitalize the first, the last and each important word. Capitalize words like *and, it, of to, a,* and *only* when they are the first or last word in the title. Rewrite each title using correct capitalization. Written titles of books must also be underlined!

harry potter and the sorcerer' stone _____

the courier journal _____

a light in the attic _____

Draw a line between the complete subject and the complete predicate.

1. My grandmother tried to get her cat out of the tree.
2. Uncle Barry and Aunt Sue retrieved the cat easily.

Lesson #11

Nate, Sean and Jonah take chorus, drama, and band. Jonah and Sean do not like drama best. Jonah's favorite is not band. What is each boy's favorite type of class?

Nate _____ Sean _____ Jonah _____

Complete each of the facts below.

6 x 4 = _____ 9 x 7 = _____ 8 x 3 = _____ 7 x 6 = _____

Order each decimal from greatest to least.

31.41 34.14 31.14

Complete each of the facts below.

9 + 9 = _____ 12 – 8 = _____ 13 – 9 = _____ 9 + 5 = _____

Round to the nearest $.

$3.57 $94.68 $115.23 $7.19

71.49	12.91	31.19	25.43
+ 31.93	+ 4.27	+ 18.63	+ 6.18

The answer to an addition problem is called _____.

The answer to a subtraction problem is called _____.

Lesson #12

An adverb describes a verb. They tell how, when or where. Many adverbs telling how end with *–ly*. Circle the adverb in each sentence.

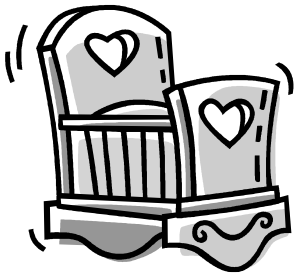

1. Amanda and I waited inside for Marsha.
2. Tammy gently put her baby sister in the crib.
3. We often go to the Louisville Bats baseball games.

Adverbs can also be used to make comparisons. Add *–er* to short adverbs to compare two actions. Add *–est* to compare three or more actions. For most adverbs ending with *–ly* use *more* to compare two actions and *most* to compare three or more actions. Use the word in parenthesis to complete the sentence. Add *more* or *most* if needed.

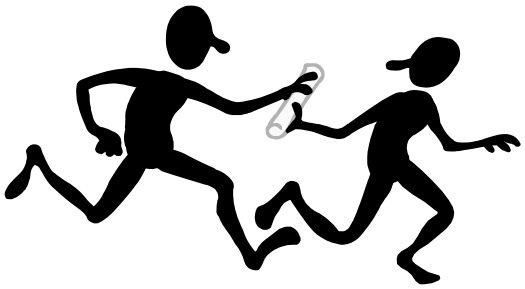

1. Today we practiced _____ than we did yesterday. (long)
2. Does Anthony throw _____ than Shaun? (fast)
3. Richie's relay team ran _____ than my brother's team. (swiftly)

Good is an adjective that describes nouns. Well is an adverb that describes verbs. Use well or good in the sentences below.

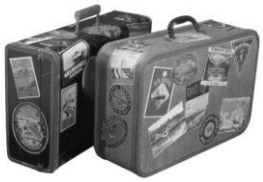

1. Corey's vacations are all _____.
2. He plans _____ for his adventures.
3. His roadmaps are _____ for directions.
4. Photos help him remember his trips _____.

Lesson #13

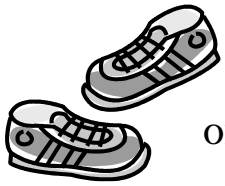

Dale bought a pair of sneakers on sale for $33.95. This was $12.95 less than the original price. What was the original cost of the sneakers?

Match the type of line to the correct word.

Line
Line segment
Ray

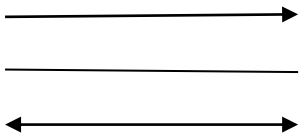

Circle the two figures that are congruent.

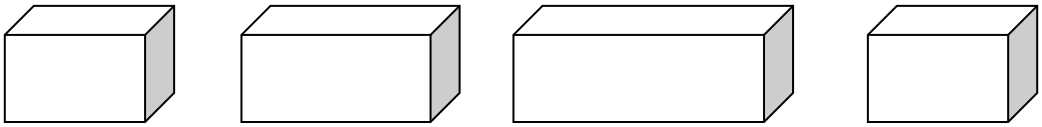

Write *nine and seven-tenths* in standard form.

623	119	335	410
x 31	x 56	x 22	x 18

Find the value of the expressions.

48 ÷ n if n = 6

7 x m if m = 8

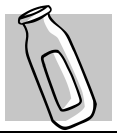

1 quart = _____ pints

Lesson #14

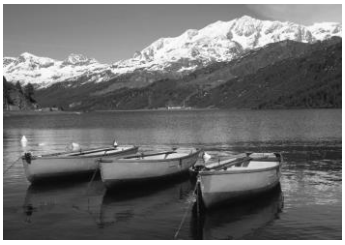

A prepositions show the connection between other words in a sentence. Examples include *about, at, beside, by, for, of, off, over, to, under,* and *with.* Underline the preposition in each sentence.

1. Jen walked by the lake yesterday.
2. We talked about the game as we rode home.
3. The ball rolled under the couch.

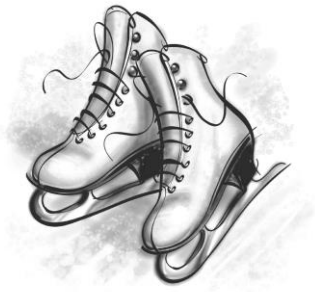

A prepositional phrase begins with a preposition and ends with a noun or pronoun. Circle the complete prepositional phrase in each sentence.

1. Marian stumbled across the skating rink.
2. She wobbled on her new skates.
3. Sophie skated beside her.

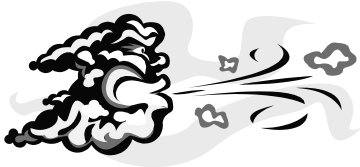

Fill in the blank with an adverb of your choice.

1. We heard the wind howling _____ through the trees.
2. My sister and I snuggled _____ under the blankets.
3. The moon was shining _____ !

Singular means _____.

Plural means _____.

Lesson #15

Circle your answer.

Length times width is the way to find *perimeter/area.*

Tina has 6 cousins. All but one of her cousins are boys. What fraction of her cousins are boys?

120,451	423,617
- 108,693	-219,809

Round each number to complete the chart.

	Tenths	Hundredths
4.193		
6.267		

Use >, <, or =.

4.14 ◯ 4.41 9.08 ◯ 9.8 5.1 ◯ 5.10

Complete the table.

Input	X	23	35	49	56
Output	Y	36	48	62	____

The answer to a multiplication problem is called _____.

Show your work.

36 x 4 = 72 x 5 = 81 x 9 =

Lesson #16

Bat can be a noun or a verb. Write a sentence using *bat* as a noun.

Use *your* or *you're* in the sentences.

_____ father is my cousin.

I believe _____ in my class.

Write these sentences correctly. Add capital letters and end marks. Write each run on sentence as two sentences.

1. once upon a time a lovely princess lived in a castle it was huge

2. she waited for her prince to save her

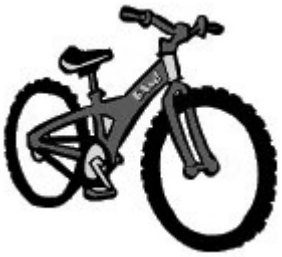

Circle each noun or pronoun in the sentences. Underline the verb(s) in the sentences. Box the adjective(s).

1. The little boy rode his new bike down the street.

2. Sam laughed at the funny jokes.

Lesson #17

The construction crew began working at 6:20 am. They worked for 3 hours and 50 minutes before taking a break. What time was the break?

36 months = _____ years
28 days = _____ weeks

49	73	415
x 31	x 36	x 15

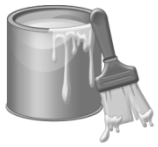

Julie bought 6 cans of paint for $10.25 each. How much did she pay for the paint?

Show your work.

77 ÷ 3 64 ÷ 4

Marbles	
Brand	Marbles per Bag
Kit's Cat's Eye	50
Smoothie	65
Clear as Glass	36

Marie makes 5 equal-size groups from a bag of each brand. From which brand will she have marble left over?

_____

Lesson #18

A _____ names a person, place, or thing.

Quotation marks (“ ”) go before and after a speaker’s exact words. Add the quotation marks to each sentence.

1. Ms. Diaz asked, Have you read any good books lately?

2. I’ve read them all! Exclaimed Nick.

Always capitalize the first word of a quotation. When a quotation comes last in a sentence, use a comma to separate the quotation from the words that tell who is speaking. Put the end mark inside the quotation marks. Add a comma where needed, capitalize the first letter of the quote, add the quotation marks, and use the correct ending mark.

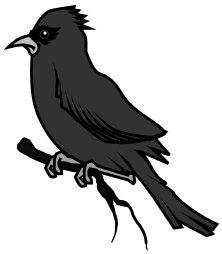

1. Brittany said all birds have feathers

2. Heidi asked can all birds fly

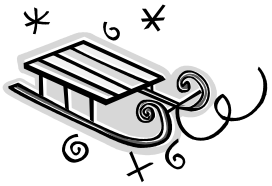

These sentences have quotations. Rewrite each sentence to include correct capitalization and punctuation.

1. Jeff announced I love to go sledding

2. Rebecca asked where do you go to sled

Lesson #19

Find the start time.

Start time: _____

End: 11:50 P.M.

Elapsed Time: 1 hour 10 minutes

Write each fraction in simplest form.

$\frac{12}{15} =$ $\frac{9}{9} =$ $\frac{12}{20} =$

Order the fractions from least to greatest. $\frac{1}{2}$ $\frac{1}{8}$ $\frac{1}{4}$

Rewrite each improper fraction as a mixed number.

$\frac{13}{5}$ $\frac{19}{3}$ $\frac{26}{4}$ $\frac{32}{6}$

Solve. Write your answer in simplest form.

$\frac{2}{5} + \frac{4}{5} =$ $\frac{12}{15} - \frac{6}{15} =$

$$\begin{array}{r} 4\frac{4}{5} \\ -1\frac{3}{5} \\ \hline \end{array} \qquad \begin{array}{r} 1\frac{3}{8} \\ +\,3\frac{4}{8} \\ \hline \end{array}$$

Maddie is 62.5 inches tall. Her younger brother is 3.75 inches shorter than she is. How tall is Maddie's brother?

The answer to an addition problem is called _____.

Lesson #20

Write a short paragraph about what you have done this summer. Use the checklist below to make sure you have the correct format.

_____ There is a topic sentence and a concluding sentence.
_____ Three – five supporting details are included.
_____ Organization is logical.
_____ Mechanics/grammar is appropriate (punctuation and spelling)
_____ The writing is legible and the paragraph is indented.

Lesson #21

An angle that measures greater than 90° and less than 180° is _____.

Find the mean. 10, 12, 21, 26, 35

Use a factor tree to find the prime factors of 32.

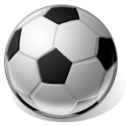

A soccer uniform cots $18.95. The team has 16 members. How much will be spent for the team's uniforms?

67	49	77	81
x 30	x 20	x 40	x 10

Solve. Then use multiplication to check. Show your work.

624 ÷ 4

Lesson #22

Look up the word *brooch* in the dictionary.
Write a synonym for brooch. Remember, synonyms means "same as".

Analogies show how two pairs of words are alike. Example: wet is to dry as hot is to cold. Read the analogies and select the word that correctly completes the analogy.

vegetable sharp hand wide

1. Fast is to slow as narrow is to _____.
2. Ball is to round as knife is to _____.
3. Banana is to fruit as carrot is to _____.
4. Toe is to foot as finger as to _____.

The suffix *–ion* changes verbs to nouns. Example: correct – correction. Add the suffix *–ion* to each verb. Sometimes the spelling may change.

act _____ explode _____ evaluate _____

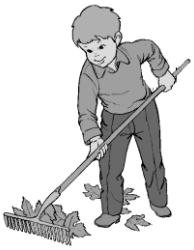

Circle the correct word in each sentence.

1. John can't go (nowhere, anywhere) until he has finished raking.
2. He never likes (anything, nothing) about yard work.

Lesson #23

Number of Books Read	
Joel	
Shawn	
Kay	
Key: Each stands for 2 books.	

Who read the most books? _____ How many were read? _____

How many books did Joel read?

_____

Find the missing numerator/denominator.

$\frac{6}{9} = \frac{2}{\_}$ $\frac{30}{40} = \frac{\_}{4}$

Order the decimals from least to greatest. 2.8 2.09 2.5 2.55

Write *7,924* in expanded form.

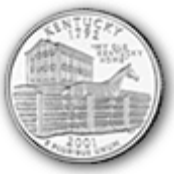

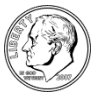

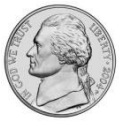

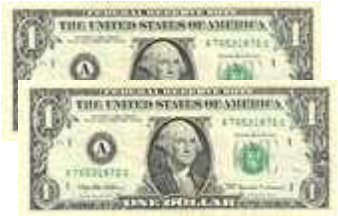

Write the amount for the money shows.

Find the median.

6, 7, 10, 8, 6, 5, 9

Lesson #24

When you list three or more items in a sentence, it is called a series. Use a comma after each item except the last one. Example: sausage, eggs and biscuit

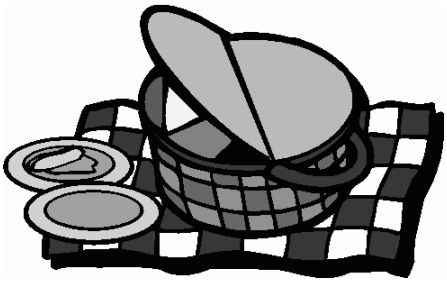

Place commas where they belong.

1. We brought sandwiches chips and cookies on the picnic.

2. Sally went to the park with Mark Angela Sam and Charlie.

Commas are used when you begin to answer a question with *well, yes* or *no.* Use a comma after these words. Commas are also used when you address a person, or to speak directly to that person. Example: Well, Mary, I am so excited to see you!

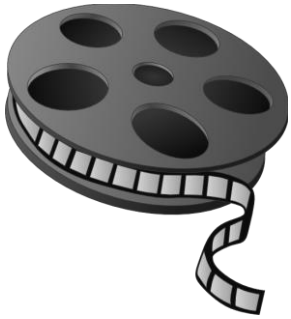

Place a comma(s) where it belongs in each sentence.

1. Yes you can go to the movies.

2. We wondered Mary where you went for vacation.

Write 2 synonyms for huge.

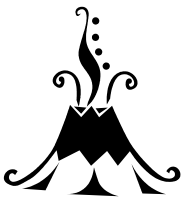

Subject pronouns include *I, you, he, she, it, we, you* and *they.* Use a subject pronoun in place of the underlined noun(s).

1. <u>Matt and I</u> watched a video about volcanoes.
   _____

2. <u>Alex and Emily</u> rode the roller coaster. _____

Lesson #25

63,145,972

1. Write the digit in the millions place. _____
2. Write the value of the 4. _____
3. Write the value of the 3. _____

24 ÷ 3 =	56 ÷ 8 =	36 ÷ 4 =
49 ÷ 7 =	72 ÷ 9 =	48 ÷ 8 =

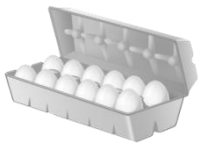

Rule: Multiply by 2 and then add 3	
4	
7	
10	

Max buys 36 eggs. Each carton holds 12 eggs. Write a number sentence that can be used to find the number of egg cartons Mark buys.

Find the value of expression.

v ÷ 8 if v = 32

54 ÷ b if b = 6

Write the first four multiples of each number.

9:
12:
20:

Write an equivalent fraction for each fraction shown.

$\frac{9}{12} =$

$\frac{5}{7} =$

$\frac{10}{16} =$

Lesson #26

Write two paragraphs about what your favorite animal. Use an encyclopedia to find out information. Make sure the writing is in your own words – not copied from your source. Use the checklist below to make sure you have the correct format.

_____ There is a topic sentence and a concluding sentence.
_____ Three – five supporting details are included.
_____ Organization is logical.
_____ Mechanics/grammar is appropriate (punctuation and spelling)
_____ The writing is legible and the paragraph is indented.

_____
_____
_____
_____
_____
_____
_____
_____
_____
_____
_____
_____
_____
_____
_____
_____
_____
_____
_____
_____

Lesson #27

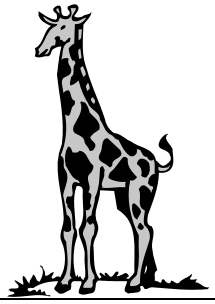

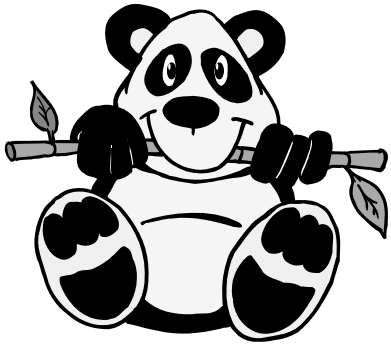

5 + 8 =	12 + 2 =	9 + 4 =	7 + 3 =	8 + 8 =
9 + 8 =	3 + 8 =	6 + 8 =	9 + 9 =	7 + 7 =
7 + 5 =	8 + 2 =	3 + 9 =	4 + 6 =	5 + 6 =
2 + 6 =	11 + 4 =	6 + 6 =	12 + 5 =	4 + 9 =
7 + 3 =	7 + 8 =	10 + 10 =	4 + 7 =	2 + 7 =
7 + 9 =	13 + 1 =	15 + 5 =	8 + 5 =	5 + 7 =

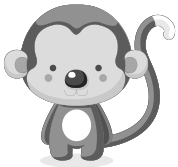

12 – 8 =	16 – 9 =	14 – 7 =	10 – 6 =	11 – 5 =
18 – 9 =	9 – 2 =	11 – 3 =	12 – 3 =	16 – 9 =
16 – 8 =	17 – 9 =	20 – 5 =	10 – 2 =	13 – 6 =
13 – 8 =	15 – 9 =	18 – 8 =	12 – 6 =	11 – 4 =
19 – 0 =	7 – 3 =	14 – 9 =	14 – 6 =	10 – 8 =
8 – 5 =	12 – 9 =	15 – 7 =	13 – 6 =	14 – 8 =

6 x 9 =	8 x 8 =	4 x 9 =	7 x 5 =	4 x 4 =
7 x 7 =	6 x 6 =	9 x 9 =	10 x 8 =	11 x 3 =
4 x 8 =	3 x 9 =	8 x 7 =	8 x 3 =	9 x 10 =
16 ÷ 2 =	24 ÷ 6 =	72 ÷ 8 =	21 ÷ 7 =	36 ÷ 4 =
30 ÷ 6 =	50 ÷ 10 =	27 ÷ 9 =	20 ÷ 5 =	64 ÷ 8 =

Lesson #28

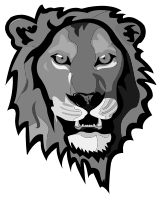

Use *more* or *most* to complete each sentence.

1. The lion is _____ social than any other cat.
2. It is _____ likely than another cat to live in a group.
3. Lions are the _____ courageous of all animals.

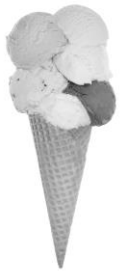

Use *I* or *me* to complete each sentence.

1. Alex and _____ had an ice cream cone after the game.
2. He gave _____ fifty cents to pay for his.
3. Mom took Tony and _____ to the skate park.
4. Tony and _____ had a lot of fun.

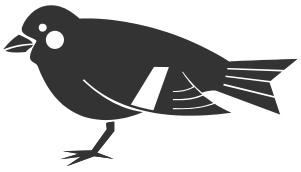

Circle the preposition. Underline the prepositional phrase. Refer back to Lesson #14 if needed.

1. The nests of many birds are small.
2. The yellow finches fluttered around the bird feeder.
3. The cardinals hovered over the bird bath.

Lesson #29

Show your work.

891 x 34	902 x 56	771 x 16
4,912 x 9	81,72 x 4	1,661 x 27
41,781 ÷ 19	6,832 ÷ 8	984 ÷2
7624 ÷ 16	40,896 ÷ 36	72,090 ÷ 10

Lesson #30

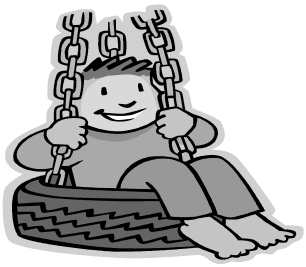

Verbs that do not add *–ed* to show past action are called irregular verbs. Complete the chart to show the past tense and the past tense with a helping verb.

Present	**Past**	**Past with Helping Verb**
Begin	_____	(has, had, have) _____
Break	_____	(has, had, have) _____
Bring	_____	(has, had, have) _____
Come	_____	(has, had, have) _____
Drive	_____	(has, had, have) _____
Eat	_____	(has, had, have) _____

Use the correct form of the verb in parenthesis to show past action.

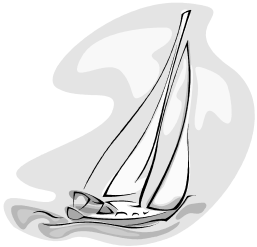

1. My uncle had _____ Mike sailing lessons. (give)
2. They had _____ many sailing trips together. (take)
3. Mike _____ his friend Tyler to join them one day. (tell)
4. Everyone _____ a big lunch on the island. (eat)